Name: _____ Date: _____

Bohr-Rutherford Diagram	Lewis Diagram
Hydrogen, H P = ____ E = ____ N = ____	
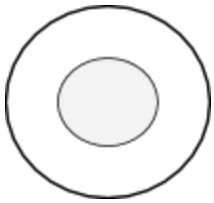	
Lithium, Li P = ____ E = ____ N = ____	
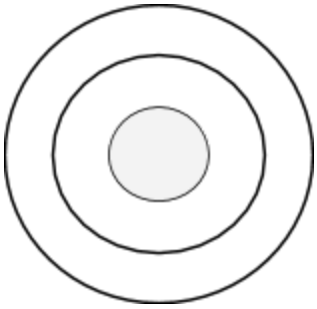	
Oxygen, O P = ____ E = ____ N = ____	
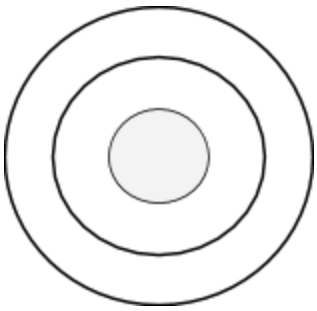	
Boron, B P = ____ E = ____ N = ____	
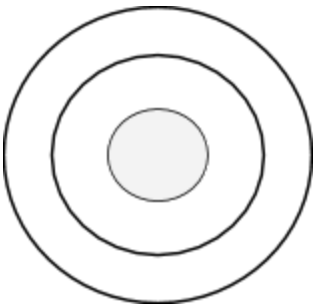	

 © workulum.com